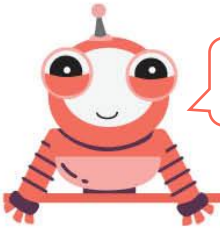

As recommended by gov.uk

Home Learning Pack

Year 1

Week 2

27/04/2020

Take a picture while you work through this booklet and tweet us **@ClassroomSecLtd** using the hashtags **#CSKids** and **#HomeLearningHero** to be in with a chance of winning a month's subscription to **classroomsecrets.co.uk**.

Monday – Ordinal Numbers

1.

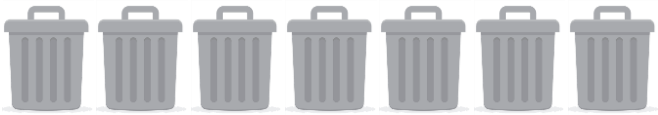

Draw a circle around the 6th bin.

2.

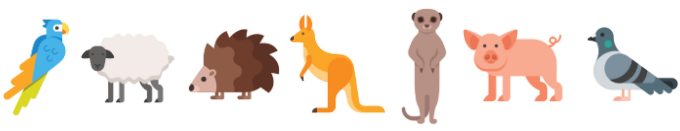

Complete the sentence.

The _____ animal is a pig.

1st 3rd 6th

3.

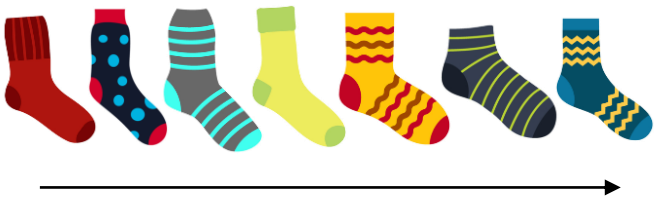

True or false? The third sock is spotty.

4. Fill in the missing numbers.

A. 2nd, 3rd, 4th, 5th, 6th, 7th, _____, 9th, 10th

B. sixth, seventh, eighth, _____, tenth

5. Write the correct letters in the boxes to crack the code.

r	f	i	u	l	p	n	l	w

2nd	fourth	5th	8th
⇩	⇩	⇩	⇩
☐	☐	☐	☐

6.

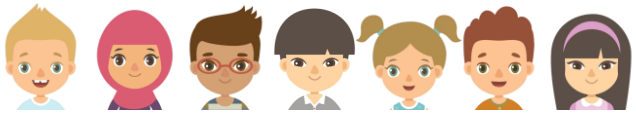

Children are waiting to go on a ride.

Ric	Arah	Sam	Tom	Eve	Jay	Ivy

Lee joins the line between Sam and Tom.

What position is Lee in?

7.

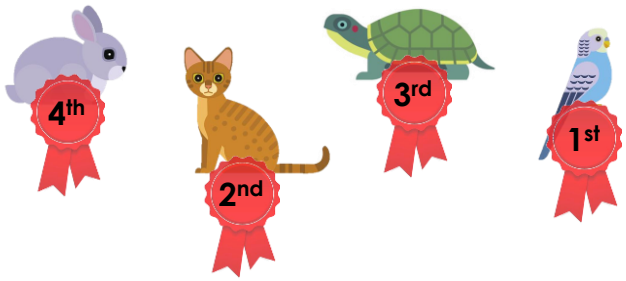

The pets had a race.

Belle says the rabbit came first.
Is she correct? Convince me!

© Classroom Secrets Limited 2020
Visit kids.classroomsecrets.co.uk for online games to support learning.
Join our Group: Coronavirus Home Learning Support for Teachers and Parents

Monday – Writing Challenge

Finish the alliterative minibeast poem by thinking of words to describe them starting with the same letters. Use the pictures and word bank to help you.

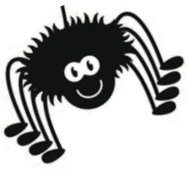

Silly Suzy spider had soft socks.

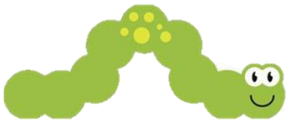

caterpillar

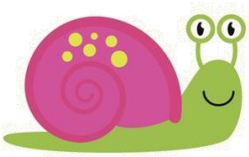

snail

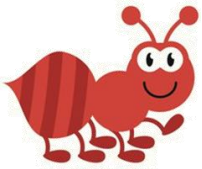

ant

Word Bank

crunch	crayons 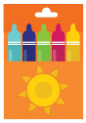	cake	carrots 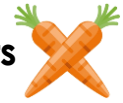
slide 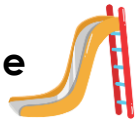	slither	sandpit	silly
adventure	amazing	apple 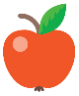	animal

Classroom secrets KIDS
© Classroom Secrets Limited 2020
Visit kids.classroomsecrets.co.uk for online games to support learning.
Join our Group: Coronavirus Home Learning Support for Teachers and Parents

Tuesday – Tens and Ones

1. Match the representations that show the same number.

A. 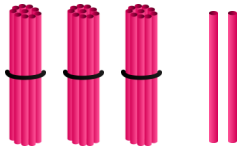

B. 46

C. 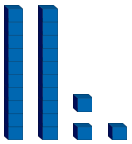

1. 2 tens and 3 ones

2. 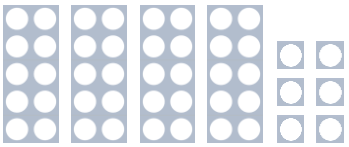

3. 32

2. Complete the sentences and draw Base 10 to represent each number.

A. 16 = ☐ ten and ☐ ones

B. 42 = ☐ tens and ☐ ones

3.

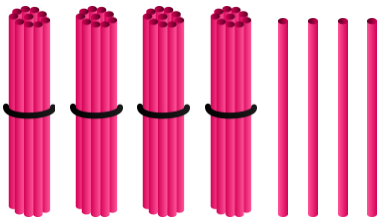

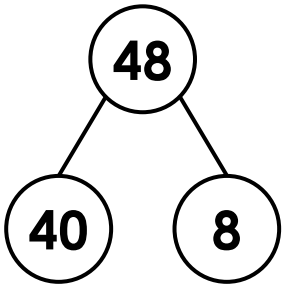

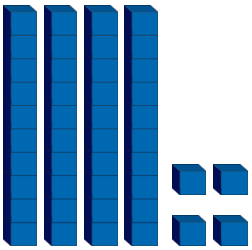

Ed has been representing the number 48 in three different ways.

Is he correct? Explain your answer.

© Classroom Secrets Limited 2020

Tuesday – Writing Challenge

Write sentences to explain the life cycle of a caterpillar. Use the pictures and word bank to help you.

1.

_____

_____

_____

2.

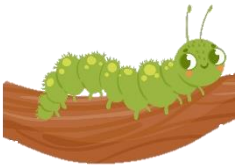

_____

_____

_____

3.

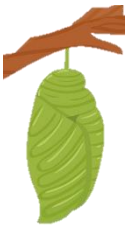

_____

_____

_____

4.

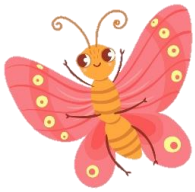

_____

_____

_____

Word Bank

eggs	caterpillar	chrysalis	butterfly
leaf	grows	changes	beautiful

© Classroom Secrets Limited 2020

Visit kids.classroomsecrets.co.uk for online games to support learning.

Join our Group: Coronavirus Home Learning Support for Teachers and Parents

Wednesday – Compare Objects Within 50

1. Use the symbols >, < and = to make each statement correct.

A. 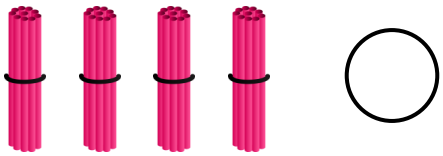 thirty-six

B. 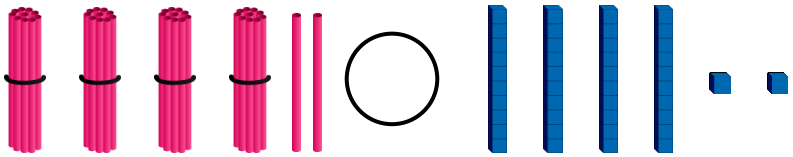

C. 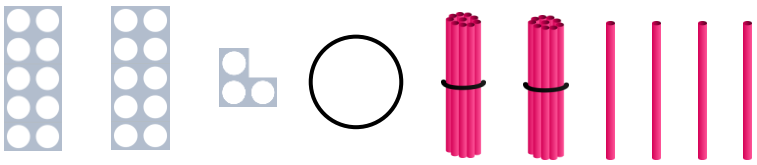

2. Complete the statements to compare the groups of objects.

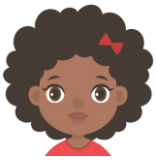

Willow

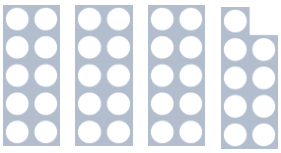

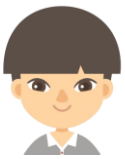

Theo

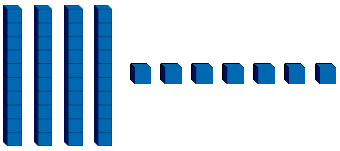

A. Willow has ☐. Theo has ☐.

B. ☐ is more than ☐.

C. ☐ has the most.

3. Use the cards below to complete the statement.

A. 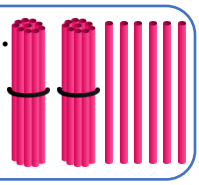

B. twenty-seven

C. 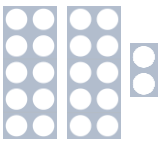

D. 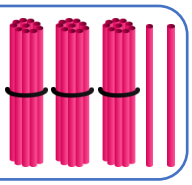

E. 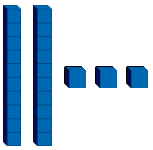

Find 3 possibilities.

1. _____ > _____

2. _____ > _____

3. _____ > _____

© Classroom Secrets Limited 2020

Wednesday – Writing Challenge

Minibeast Fact file

Create a fact file about a minibeast you are interested in. If you do not know the information you need, try finding it in a book, on the internet or by asking someone else in your house. Try and join your sentences using 'and'.

My fact file about _____

Draw a picture of your minibeast.

What does it look like?

_____

_____

_____

What does it eat?

_____

_____

_____

Where does it live?

_____

_____

_____

Interesting Fact!

_____

_____

_____

Word Bank

wings	legs	spots	shell	crawl
leaves	soil	mud	tree	fly
flower	slither	wriggly	grass	garden

Classroom secrets KIDS
© Classroom Secrets Limited 2020
Visit kids.classroomsecrets.co.uk for online games to support learning.
Join our Group: Coronavirus Home Learning Support for Teachers and Parents

Thursday – Order Numbers Within 50

Use the number cards to explore different ways of completing the statements below. You can use each card more than once.

25	36	42	39	27	48	13

☐ > ☐ > ☐ > ☐ ☐ > ☐ > ☐ > ☐

☐ < ☐ < ☐ < ☐ ☐ < ☐ < ☐ < ☐

☐ > ☐ > ☐ > ☐ ☐ > ☐ > ☐ > ☐

☐ < ☐ < ☐ < ☐ ☐ < ☐ < ☐ < ☐

☐ > ☐ > ☐ > ☐ ☐ > ☐ > ☐ > ☐

☐ < ☐ < ☐ < ☐ ☐ < ☐ < ☐ < ☐

© Classroom Secrets Limited 2020

Thursday – Writing Challenge

A Bad Day for Bumblebee

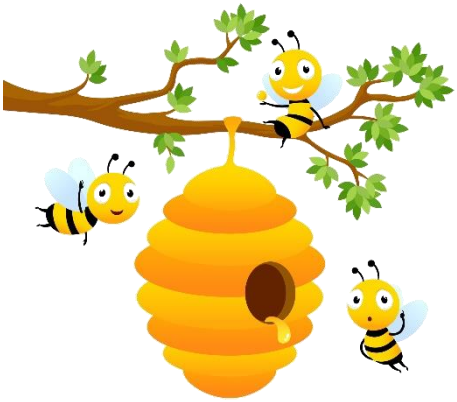

Write a story about a bee that needs some help.

Things to think about:

- What is the bee's name?
- What does it look like?
- What is the bee's problem? (*Is it lost? Has it hurt a wing? Has the honey run out?)*
- Who helps the bee? *(Another bee? A different minibeast?)*
- How do they solve the problem?

Word Bank

bee	stripy	wing	honey
worried	problem	help	friend
flower	fly	hive	happy

© Classroom Secrets Limited 2020

Friday – Writing Challenge

Workout with Alan Ant!

Write instructions for Alan and his friends about the best way to exercise and keep healthy. You can use the pictures to help you or write down your own ideas.

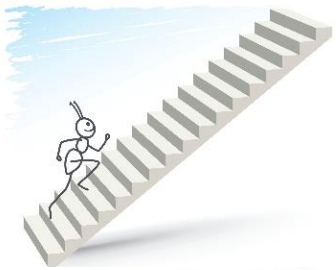

1. _____

_____

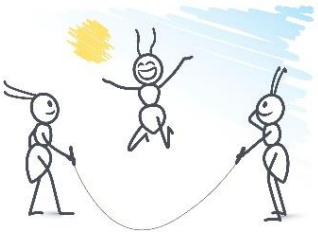

2. _____

_____

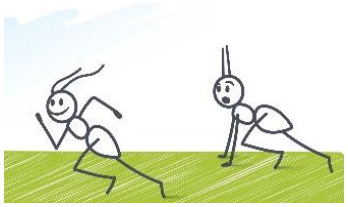

3. _____

_____

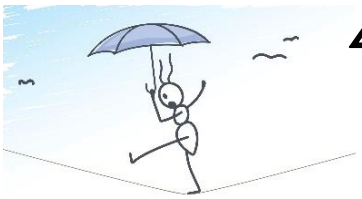

4. _____

_____

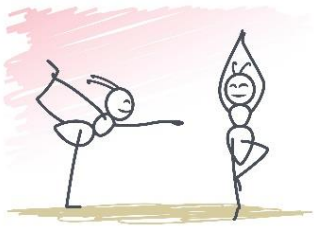

5. _____

_____

Word Bank

first	next	then	finally	run
jump	hop	skip	climb	balance

Classroom secrets KIDS
© Classroom Secrets Limited 2020
Visit kids.classroomsecrets.co.uk for online games to support learning.
Join our Group: Coronavirus Home Learning Support for Teachers and Parents

Additional Resources – Guided Reading

Amphibian Conservation Centre (Part 1)

Read the advert on the next page and answer the questions.

1. **What type of animals are at the conservation centre?**

2. **Name three things that you can do at the centre.**

3. **How many days a week is the centre open?**

4. **What is the only day that the centre is closed?**

5. **What are these called ( ) ?**

6. **Why do we use brackets?**

7. **Why do you think the telephone number is bigger than the rest of the sentence?**

8. **Would you like to visit the Amphibian Conservation Centre? Why?**

© Classroom Secrets Limited 2020
Visit kids.classroomsecrets.co.uk for online games to support learning.
Join our Group: Coronavirus Home Learning Support for Teachers and Parents

Amphibian Conservation Centre

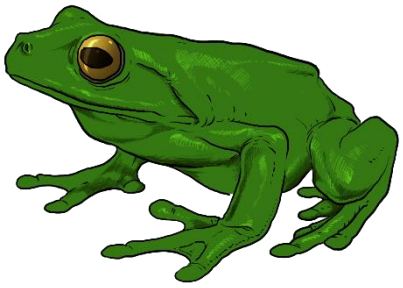
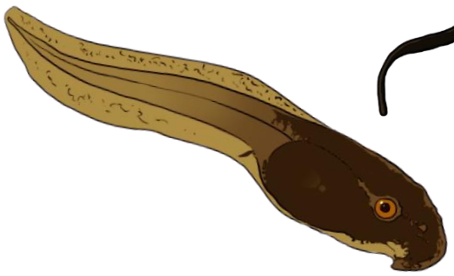
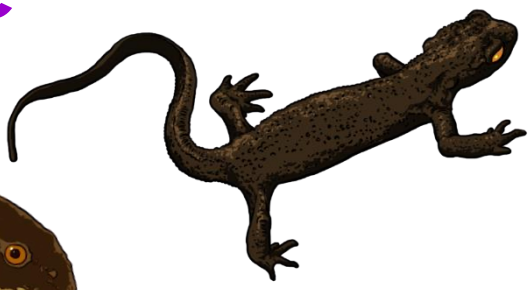

Open 9am to 6pm, 7 days a week
(except Christmas Day)

Come and visit our Amphibian Conservation Centre.
Learn about the life cycles of lots of different amphibians.
Join in with our feeding time presentations.
See our animals close up to find out about their special features.

Have lunch in our lakeside cafe and visit our gift shop.

We look forward to seeing you soon!

Amphibian Conservation Centre
Newtown
NE1 W23

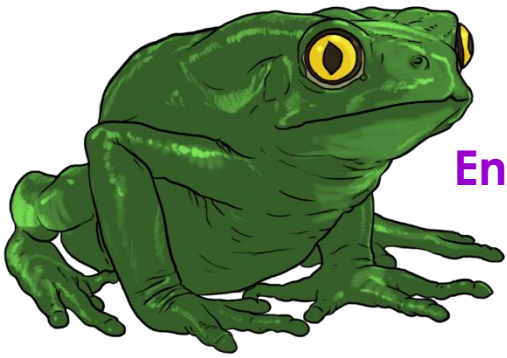

Entrance Ticket Prices
Adult: £10
Child: £5

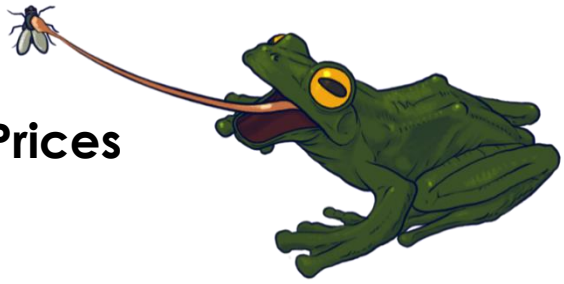

Call 09876 543211 for more information.

© Classroom Secrets Limited 2020
Visit kids.classroomsecrets.co.uk for online games to support learning.
Join our Group: Coronavirus Home Learning Support for Teachers and Parents