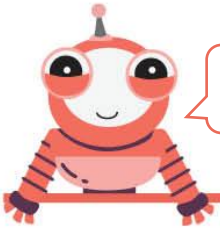

As recommended by gov.uk

Home Learning Pack

Year 2

Week 3

04/05/2020

Take a picture while you work through this booklet and tweet us **@ClassroomSecLtd** using the hashtags **#CSKids** and **#HomeLearningHero** to be in with a chance of winning a month's subscription to **classroomsecrets.co.uk**.

Monday – Fact Families

1.

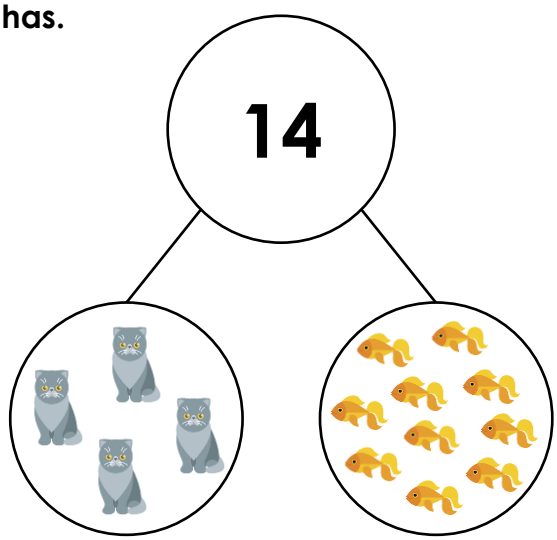

Evie has 14 pets. Using +, – and =, write the 4 calculations that show how many pets Evie has.

2.

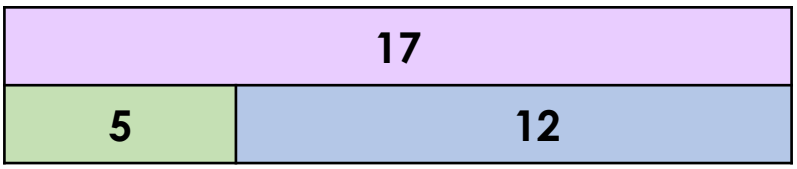

Use the bar model to complete the calculations below.

12	+		=	17		5	+		=	17
	–	5	=				–	12	=	

3.

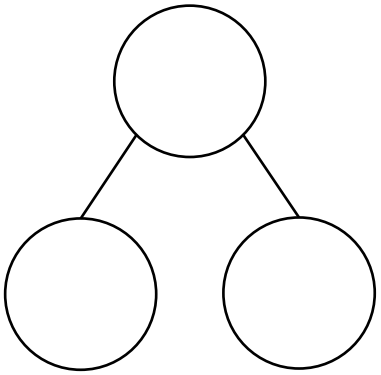

Choose two digit cards to complete the fact family. Complete the part-whole model to match.

3 5 7 9

	+		=	16
	+		=	16
16	–		=	
16	–		=	

© Classroom Secrets Limited 2020

Monday – Developing Vocabulary About the UK

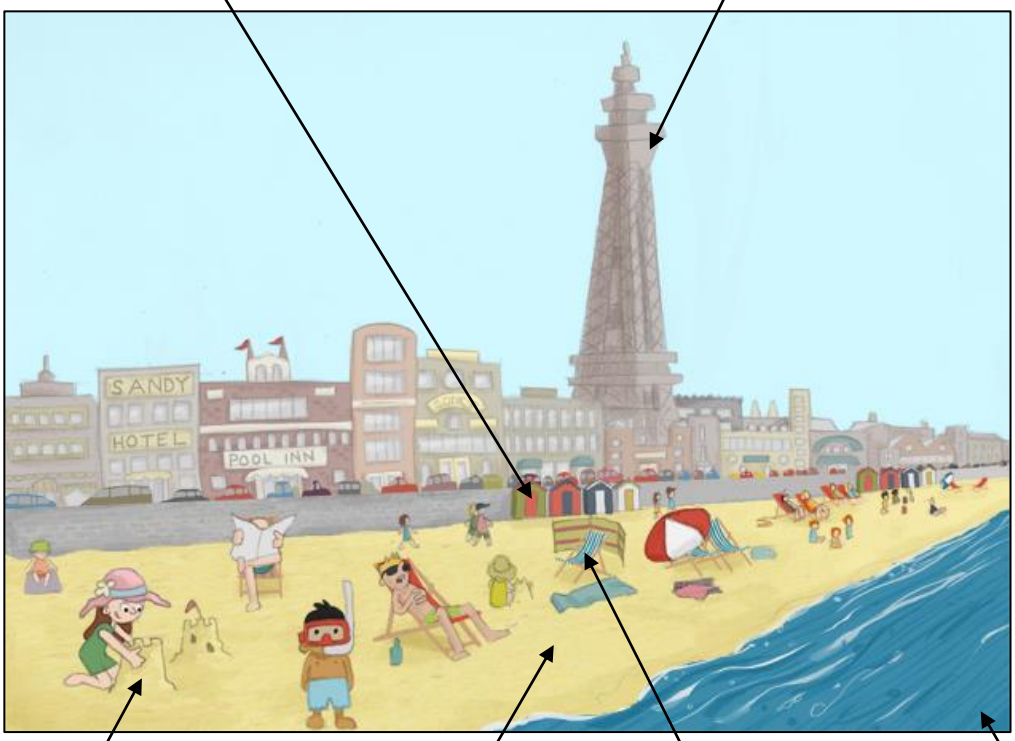

Complete the words. What other things can you label in the picture?

Write a sentence or more about the picture. Use your completed words to help you.

© Classroom Secrets Limited 2020

Tuesday – Compare Number Sentences

Arrange the loop cards so that each end is matched with a calculation of equal value.

3 + 6	11 – 4
9 + 8	5 – 4
7 – 3	4 + 5
10 + 7	15 – 2
13 + 2	6 – 2
6 – 5	4 + 4
10 – 3	3 + 5
16 – 3	12 + 3

© Classroom Secrets Limited 2020

Tuesday – Writing Challenge

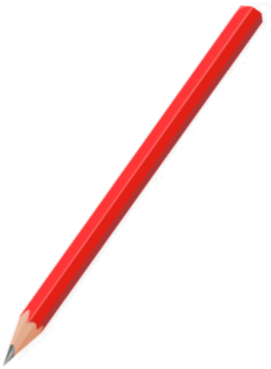

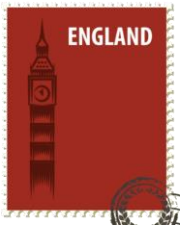

Write a postcard to a friend or relative to tell them about your week in lockdown. Include a list of all the things you have been doing and remember to use commas.

Things you could include:

- **What activities have you been doing?**
- **How is home school going?**
- **What do you miss at the moment?**
- **What are you enjoying at the moment?**

Don't forget to use capital letters and full stops!

Sentence starters

This week I have….

I really enjoyed….

I'm missing…

I have been learning…

© Classroom Secrets Limited 2020

Wednesday – Related Facts

1. Connect each calculation to the correct answer. Match each calculation to its related fact.

3 + 2 =	4	30 + 20 =	60
8 – 2 =	8	90 – 50 =	50
9 – 5 =	6	80 – 20 =	40
7 + 1 =	5	70 + 10 =	80

2. Complete A. Use your answers to complete B.

A.		B.	
3 + 4 =	☐	30 + 40 =	☐
8 – 5 =	☐	80 – 50 =	☐
6 + 2 =	☐	60 + 20 =	☐
9 – 5 =	☐	90 – 50 =	☐
6 – 4 =	☐	60 – 40 =	☐

3. Wahid buys two sweets. What related fact will he need to work out how much the sweets cost altogether?

60p 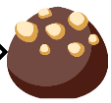

30p 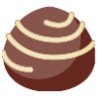

☐ + ☐ = ☐

How much would they cost? Convince me.

© Classroom Secrets Limited 2020

Wednesday – Writing Challenge

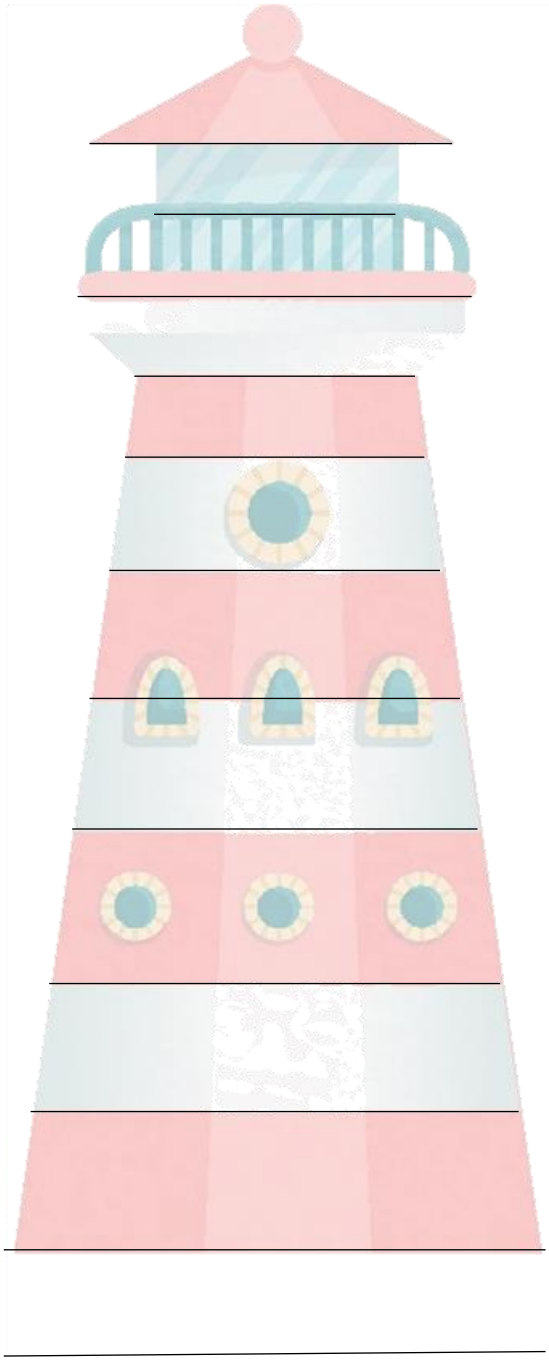

Write a shape poem about the lighthouse.
Try and include lots of long ladder letters (l l t u j y).

Word bank

lighthouse	lamp	lit	tall
tower	seagull	safe	storm
rocks	boat	stripe	paddle

© Classroom Secrets Limited 2020

Thursday – Add 2-Digit and 1-Digit Numbers

1.

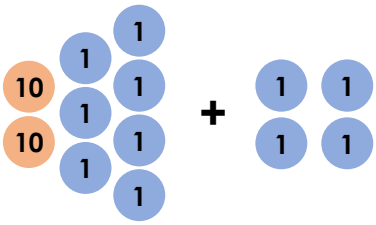

Use the place value counters and the column method below to calculate 27 + 4.

	2	7
+		4

2.

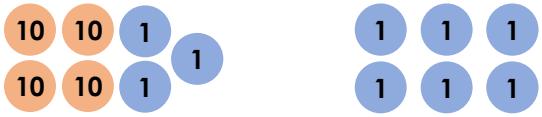

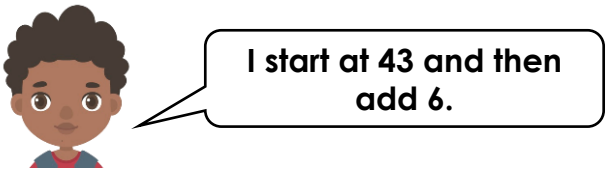

What number does Ahmed finish with?

3.

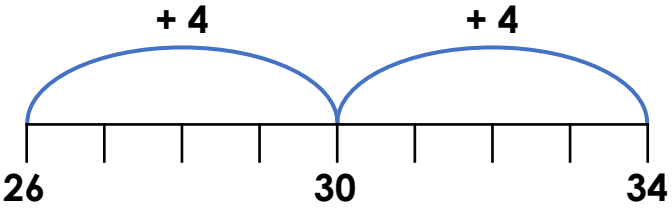

Joseph thinks 26 + 8 = 34.

Is he correct?

4.

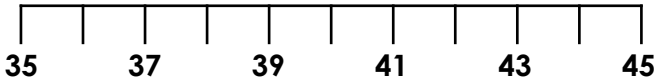

Use the number line below to solve the calculation.

35 + 7 = ☐

5.

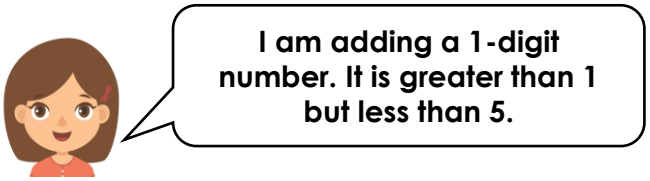

Use the clues to solve the calculation. Find 3 possibilities.

	6	9
+		☐
	☐	☐

	6	9
+		☐
	☐	☐

	6	9
+		☐
	☐	☐

6.

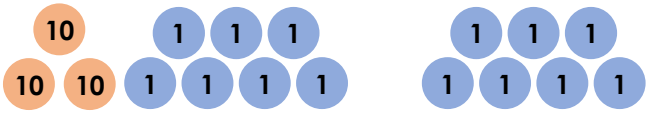

Kyle completes a calculation using place value counters.

37 + 7 = 44

Is he correct? Explain how you know.

7.

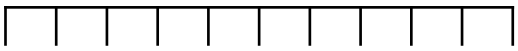

Put an 'X' next to the incorrect calculation.

A. 39 + 6 = 44 ☐

B. 9 + 17 = 26 ☐

C. 5 + 29 = 34 ☐

Use the number line to find the correct answer.

© Classroom Secrets Limited 2020

Thursday – Writing Challenge

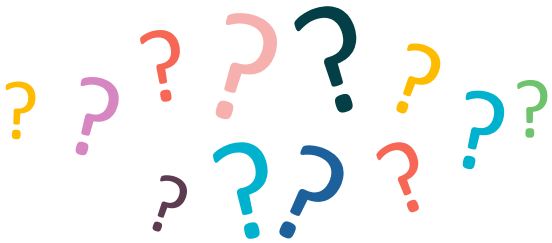

Think of different questions you could ask about the picture.

Question words

Who	What
Why	Where
When	How

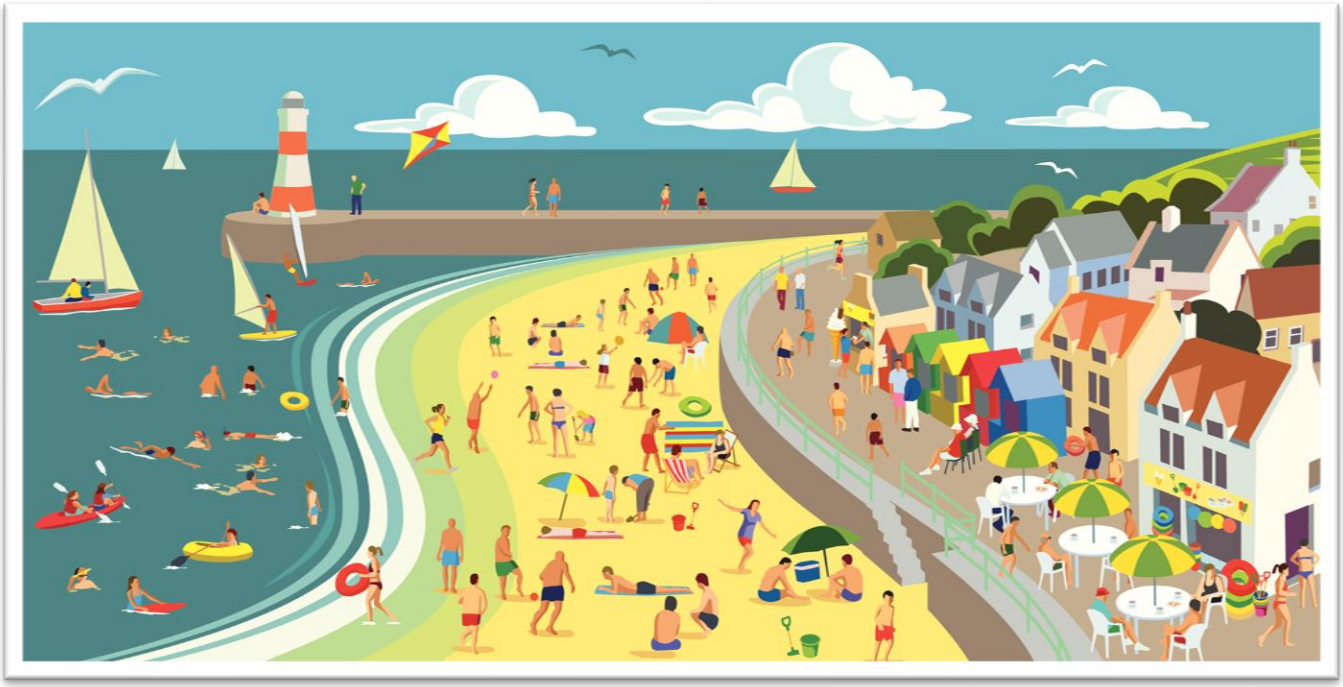

Word bank

beach	sea	sandcastle	lighthouse
café	picnic	sunny	swim
beach hut	boat	seagull	paddle

© Classroom Secrets Limited 2020

Visit kids.classroomsecrets.co.uk for online games to support learning.

Join our Group: Coronavirus Home Learning Support for Teachers and Parents

Friday – Reading Comprehension
Coastal Holidays

Read the holiday advertisement on the next page and answer the questions.

1. What is a coast?

2. Which coastal holiday would you most like to go on?

3. What does UK stand for?

4. Which holiday is the cheapest deal?

5. Have you ever been to the coast before? If so, what was it like? If not, what do you think it would be like?

6. Why do you think the brochure has pictures?

7. What is the slogan for Coastal Holidays?

8. Why do you think the writer has used short sentences in small boxes instead of writing lots of text?

© Classroom Secrets Limited 2020
Visit kids.classroomsecrets.co.uk for online games to support learning.
Join our Group: Coronavirus Home Learning Support for Teachers and Parents

COASTAL HOLIDAYS

It's time for a holiday on the coast, where the land meets the sea.

On the island of the United Kingdom, we are surrounded by the sea. We are spoilt for choice for places to visit on the coast for a much needed holiday. COASTAL HOLIDAYS have lots of fantastic deals this year. Keep reading to find some ideas for your trip…

BLACKPOOL

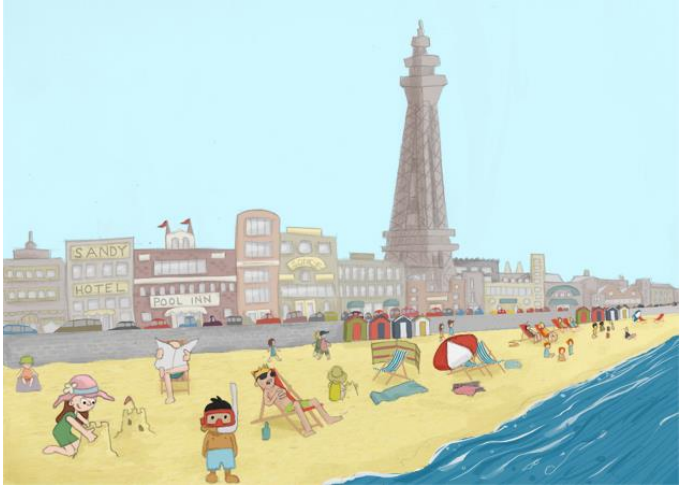

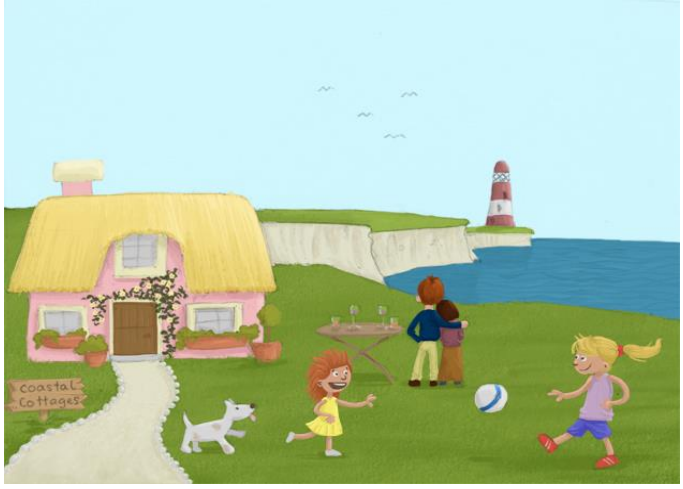

from £60 per person

Blackpool is one of the best loved seaside towns in the UK. Come and build sandcastles on the beach and paddle in the sea. Stay at The Pool Inn or Sandy Hotel and relax in our comfy rooms.

Email us at: blackpool@coastalholidays.co.uk for more information.

CORNWALL

from £67 per person

Come to Cornwall for an adventure! Look at the sea from the cliffs or the lighthouse. Stop at our Coastal Cottages for a cosy, family holiday. You won't want to go back home again!

Email us at: cornwall@coastalholidays.co.uk for more information.

Call us on…

0800 1234 5678

and book your COASTAL HOLIDAY today!

© Classroom Secrets Limited 2020
Visit kids.classroomsecrets.co.uk for online games to support learning.
Join our Group: Coronavirus Home Learning Support for Teachers and Parents